Name: _____

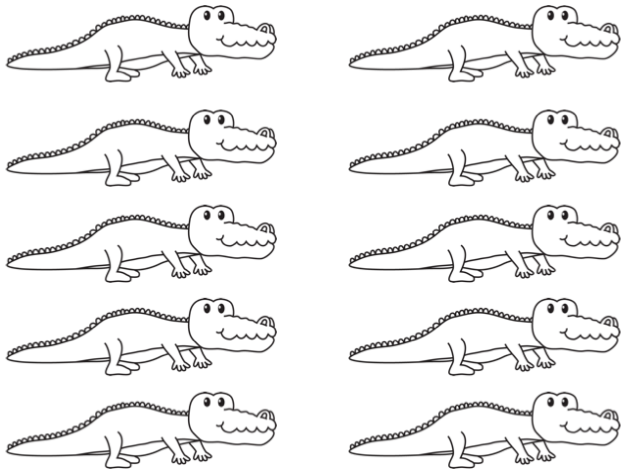

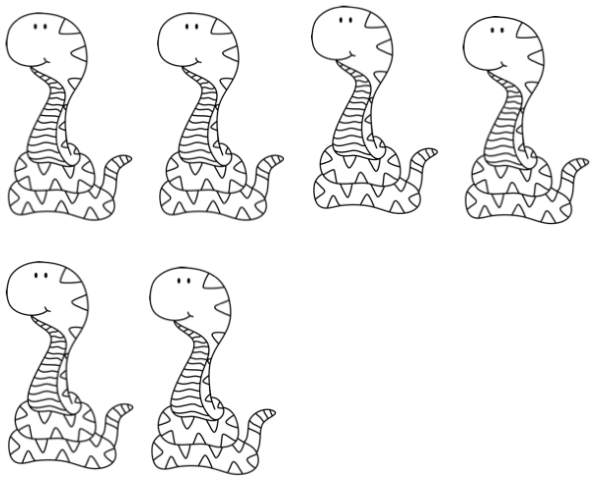

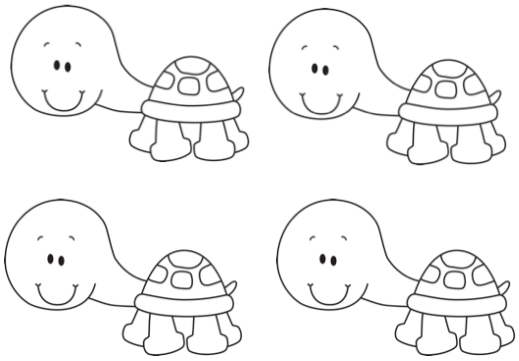

Count the animals in each box. Then, draw the same number squares as each animal in each empty box.

Name: _____

Draw a set of animals in each box. Switch papers with your partner. Have your partner draw the same number of animals in each empty box.

Name: _____

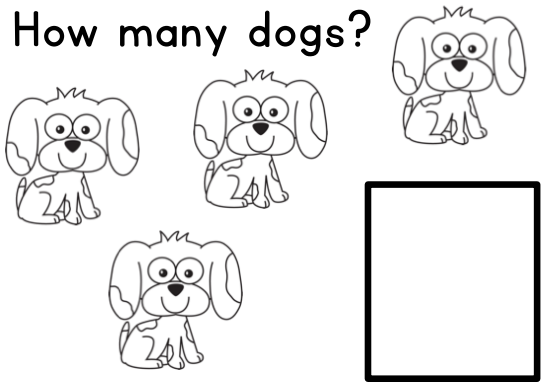

How many dogs?

Draw 1 bone for every dog and 1 more bone. How many bones?

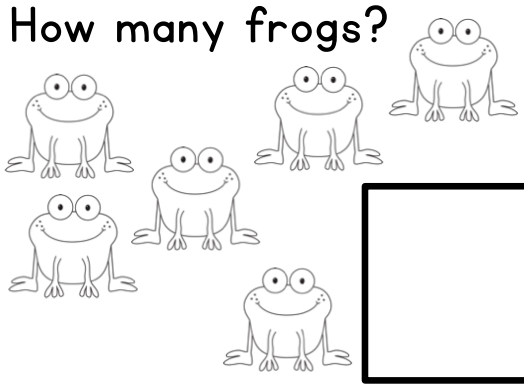

How many frogs?

Draw 1 bug for every frogs and 1 more bug. How many bugs?

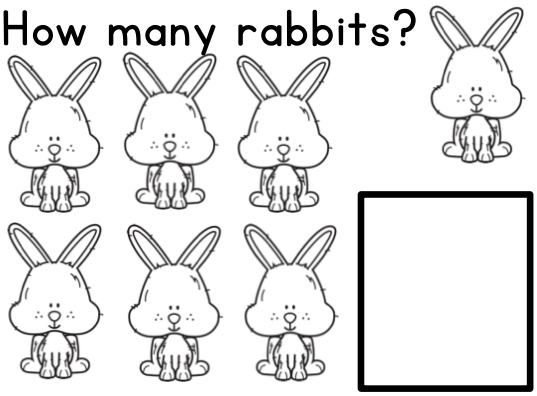

How many rabbits?

Draw 1 carrot for every rabbit and 1 more carrot. How many carrots?

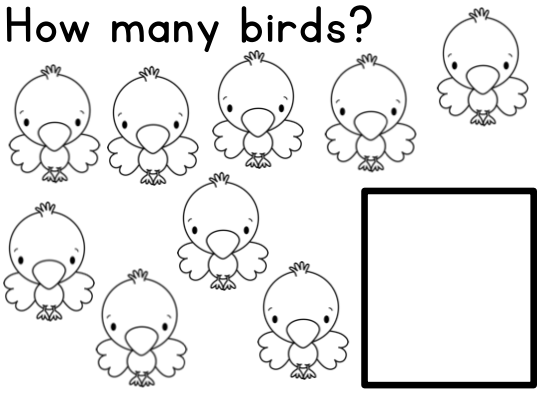

How many birds?

Draw 1 worm for every bird and 1 more worm. How many worms?

Name: _____

Roll the die. Draw the dots in the first box. Then, draw a set of cubes that has one more. Write the number in the box.

Name: _____

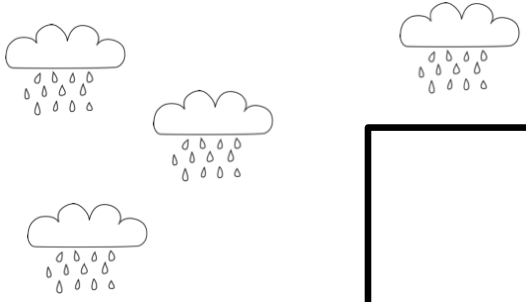

How many rain clouds?

Draw a set of umbrellas that is 1 less. How many umbrellas?

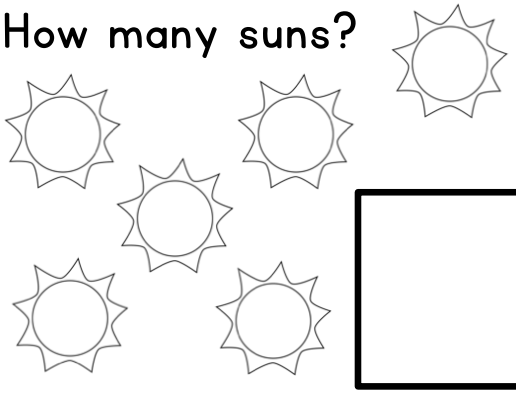

How many suns?

Draw a set of sunglasses that is 1 less. How many sunglasses?

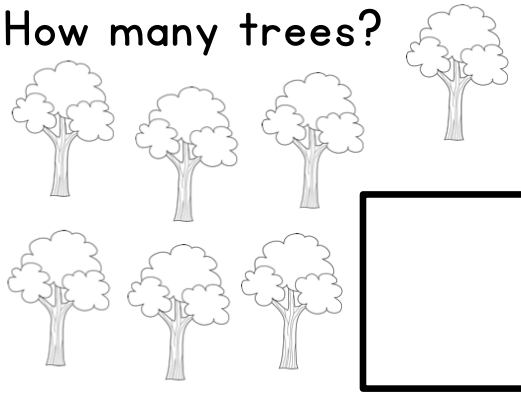

How many trees?

Draw a set of apples that is 1 less. How many apples?

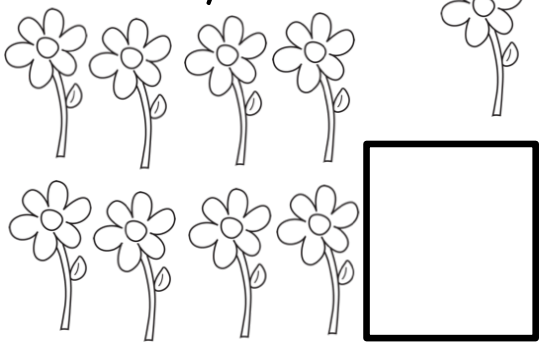

How many flowers?

Draw a set of leaves that is 1 less. How many leaves?

Name: _____

Roll the die. Draw the dots in the first box. Then, draw a set of cubes that has 1 less more. Write the number in the box.

Name: _____

Count the objects. Write how many. Complete each sentence to compare the numbers.

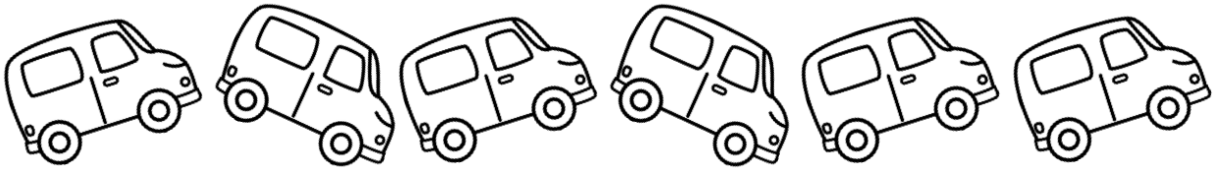

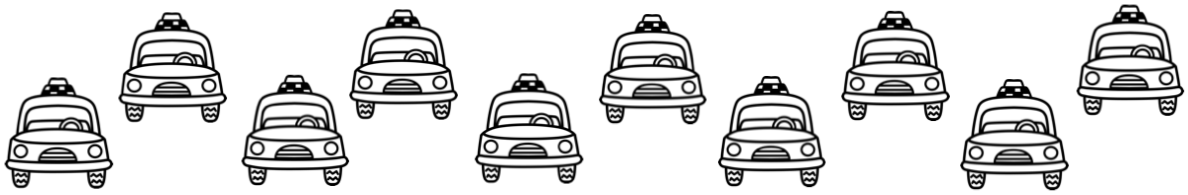

_____ is more than _____.

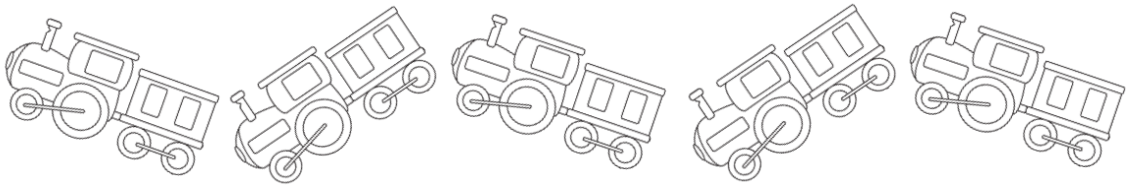

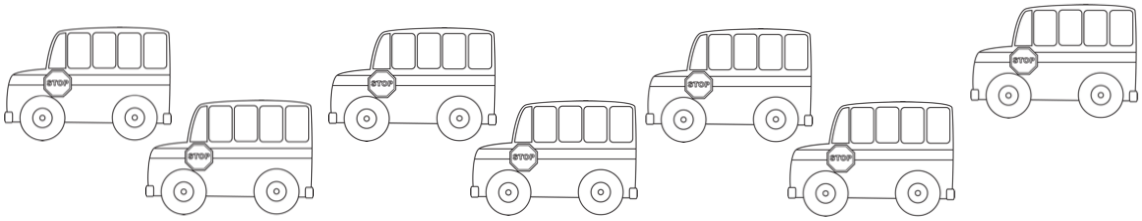

_____ is more than _____.

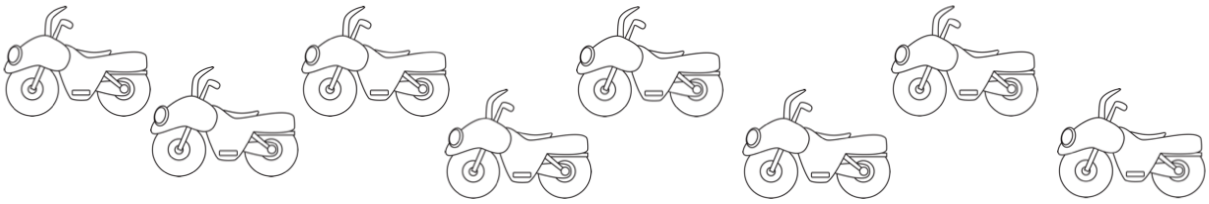

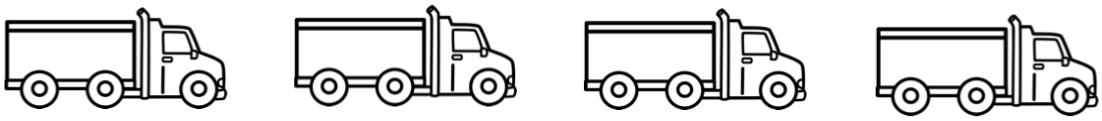

_____ is more than _____.

Name: _____

Roll a die. Draw a set of cubes to match the number. Write the number. Roll and repeat. Complete each sentence to compare the numbers.

_____ is more than _____.

_____ is more than _____.

_____ is more than _____.

Name: _____

Count the objects. Write how many. Complete each sentence to compare the numbers.

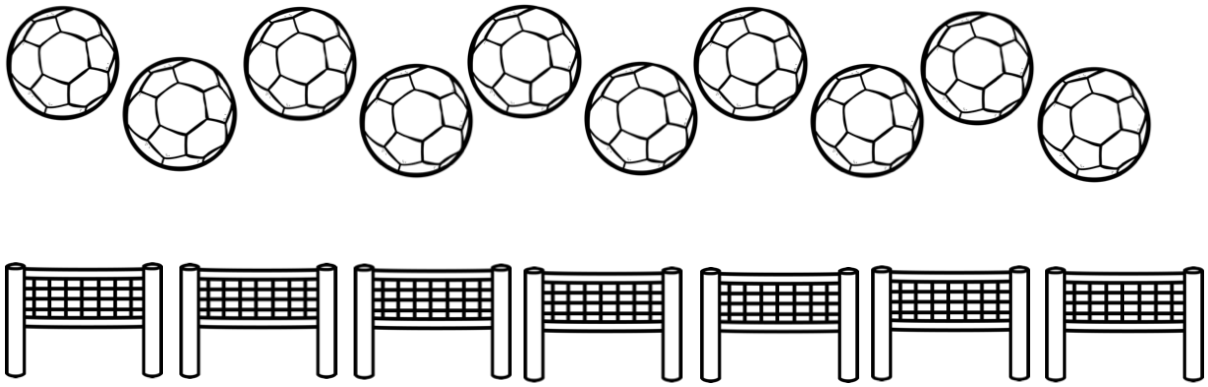

_____ is less than _____.

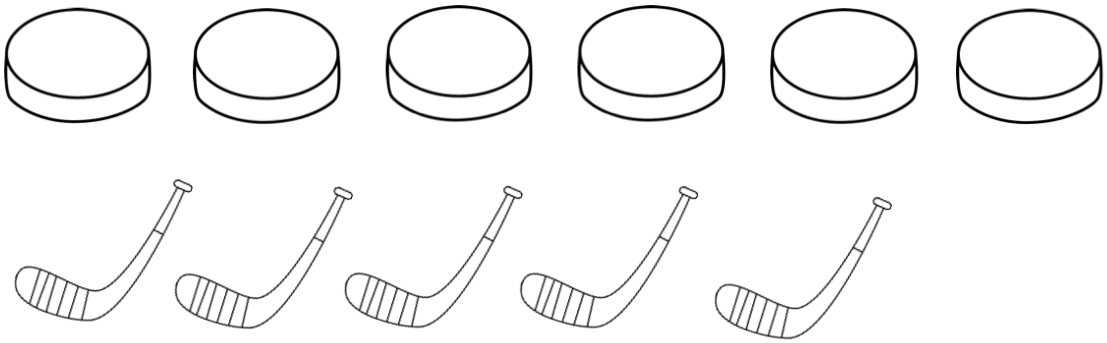

_____ is less than _____.

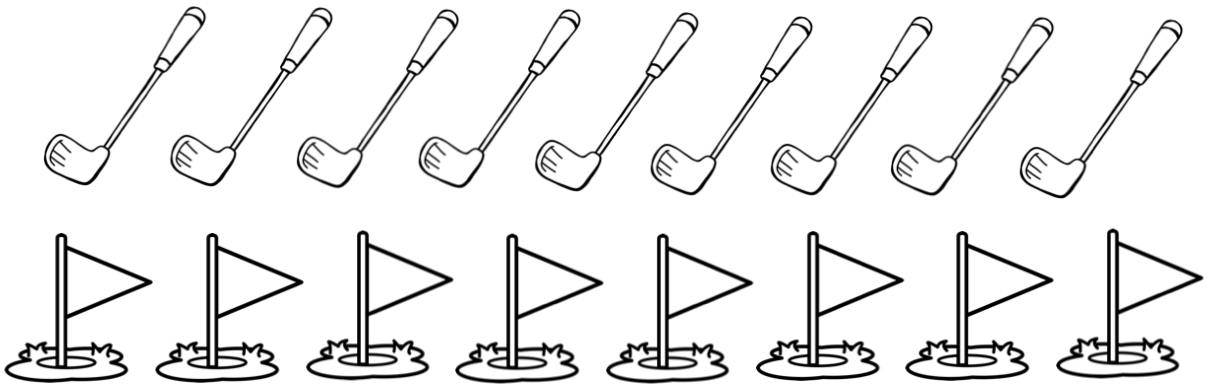

_____ is less than _____.

Name: _____

Roll a die. Draw the dots in the box. Draw a set of cubes to match the number. Roll and repeat.

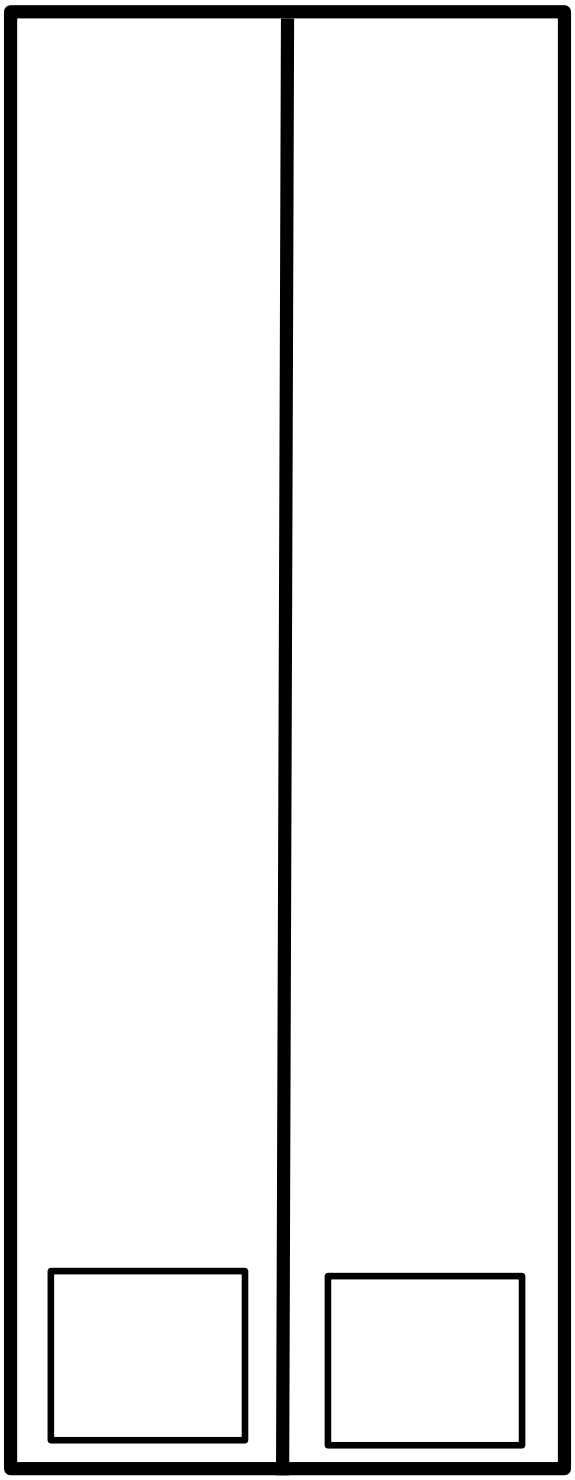

is less than

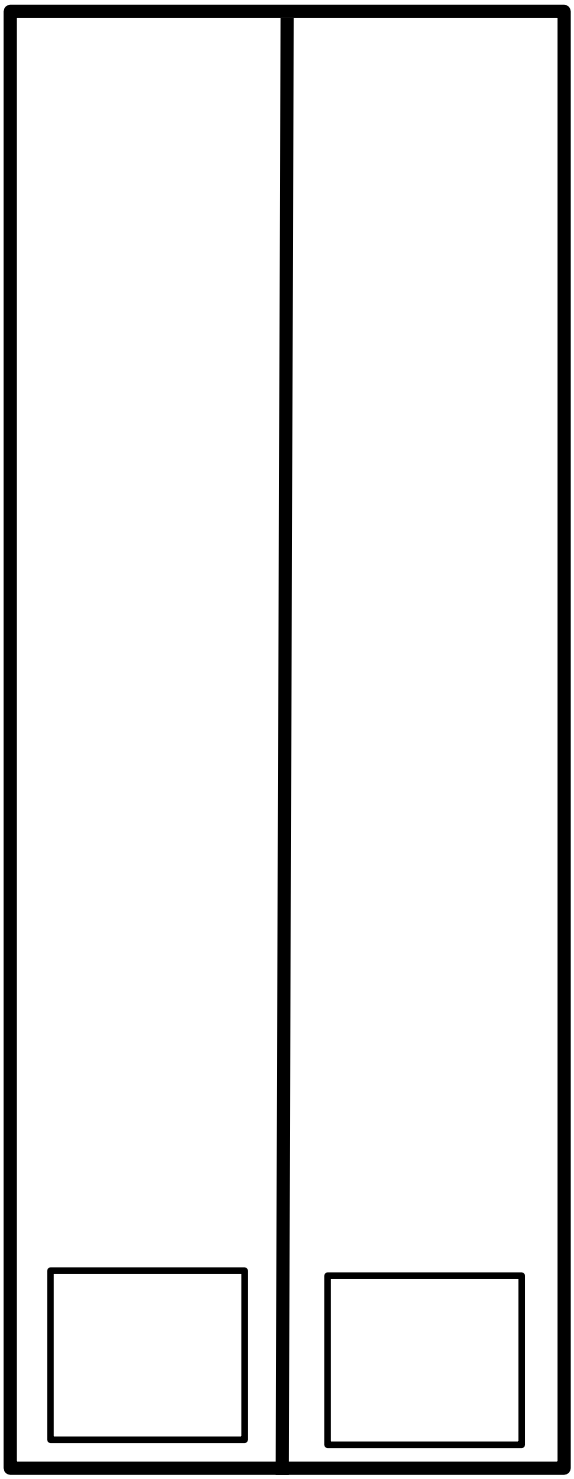

is less than